Den Umfang von Figuren bestimmen

1.

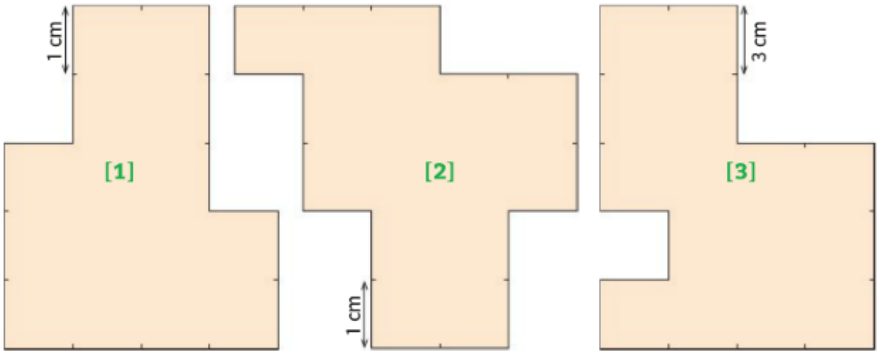

Bestimme den Umfang jeder Figur:

U = _____ U = _____ U = _____

2.

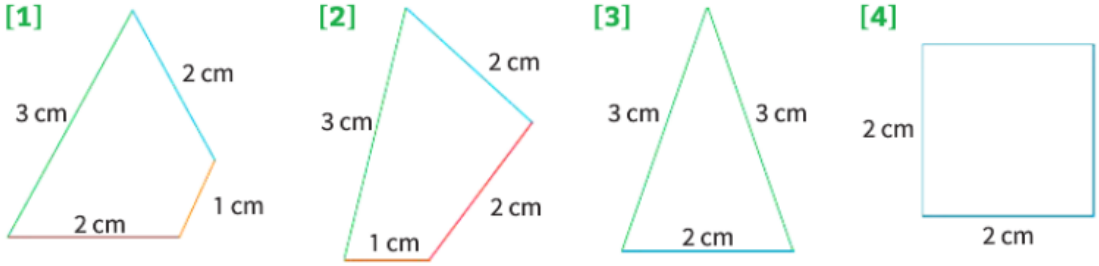

Berechne den Umfang:

U = _____ U = _____ U = _____ U = _____

Wie lang ist der Zaun der Weide? Wie lang ist eine Runde der Kartbahn?

a)

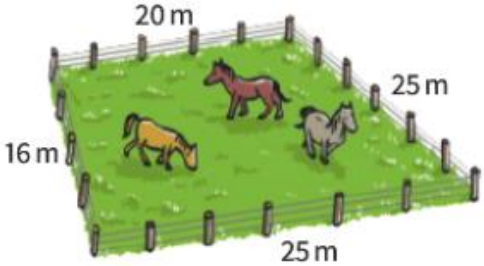

b)

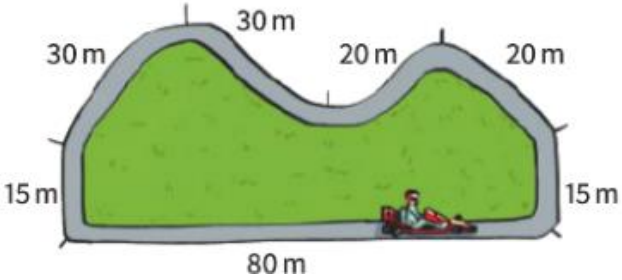

U = _____ U = _____

Übertrage ins Heft. Miss den Umfang der Figur. Wie lang ist er?

a)

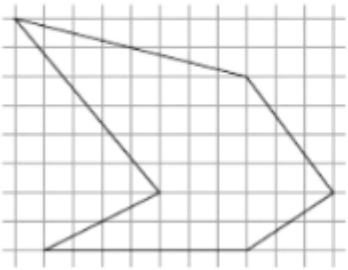

b)

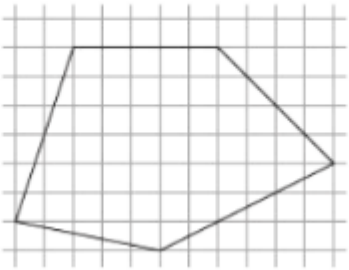

c)

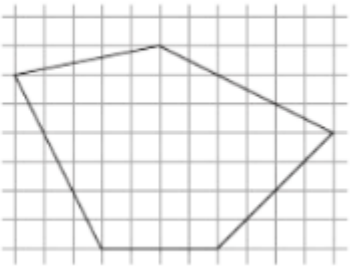

U = _____ U = _____ U = _____